Summer 2025 Unit 1.1

1.

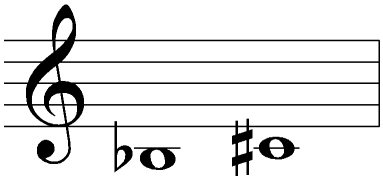

The pitches notated above are

(A) A-flat, B-sharp

(B) B-flat, C-sharp

(C) C-flat, D-sharp

(D) G-flat, A-sharp

2.

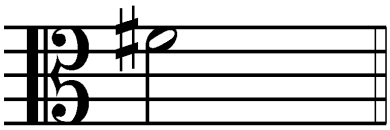

The pitch shown on the staff above is

(A) E-sharp

(B) F-sharp

(C) G-sharp

(D) A-sharp

Summer 2025 Unit 1.1

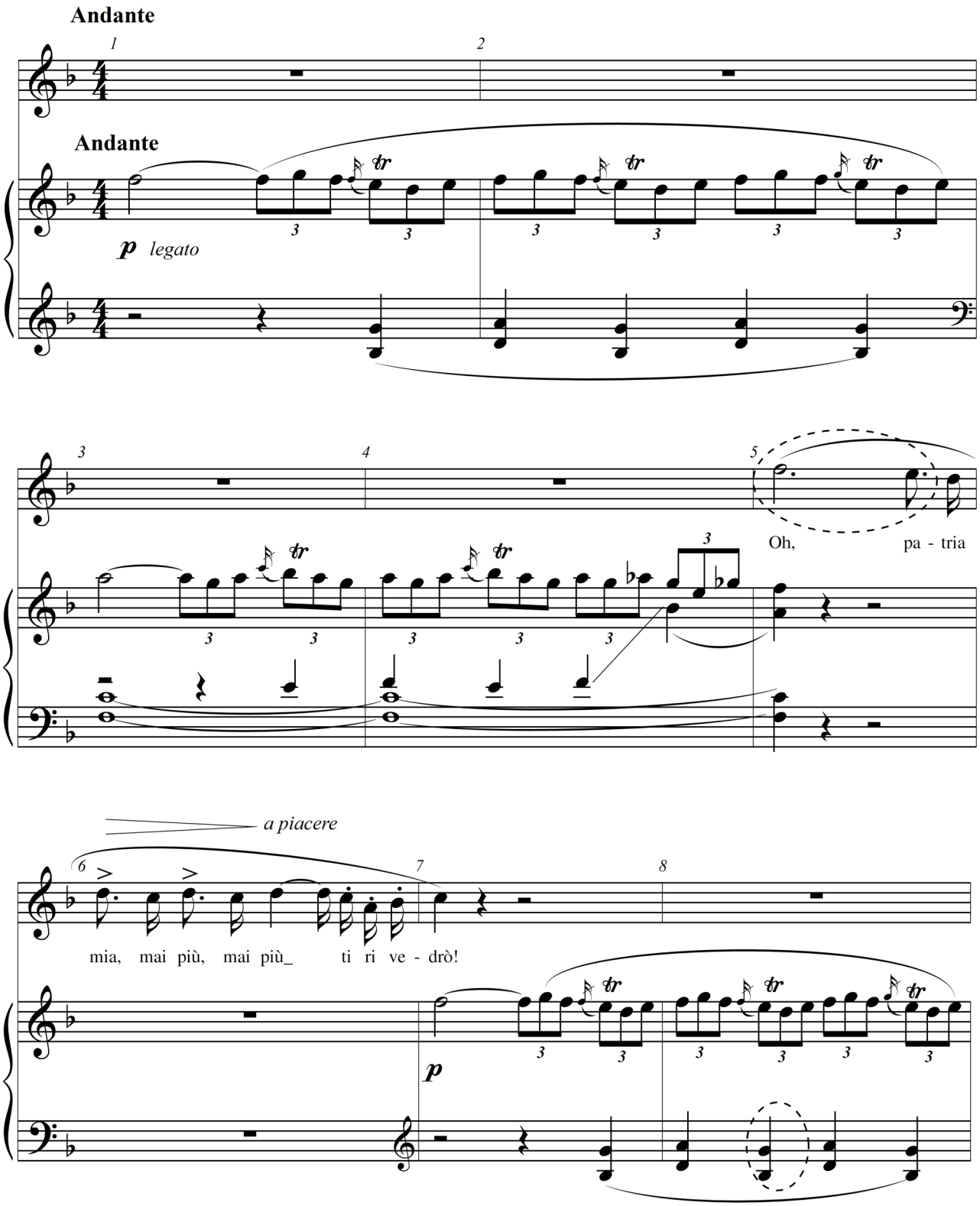

The following question is based on the excerpt below, which is for soprano and piano.

Summer 2025 Unit 1.1

3. In measure 8, the circled pitches are

(A) B and G

(B) B-flat and G

(C) D and B

(D) D and B-flat

4.

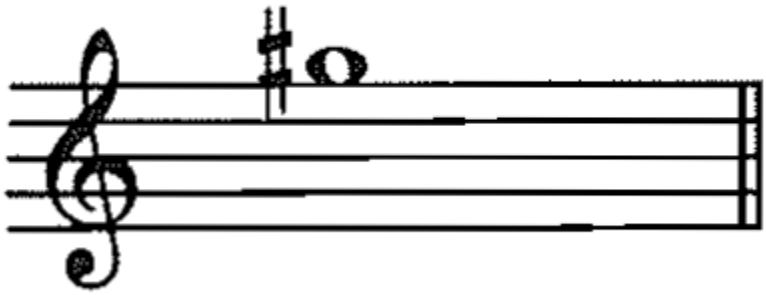

Which of the following is the enharmonic equivalent of the pitch above?

(A) 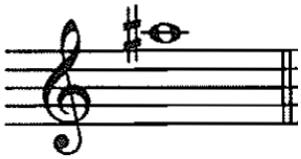

(B) 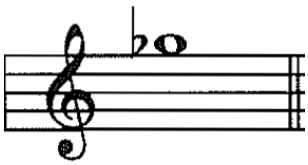

(C) 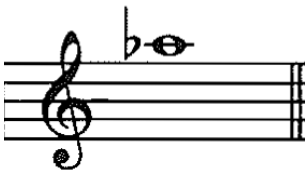

(D) 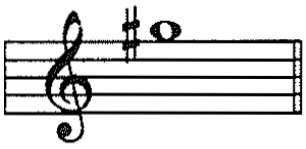

Summer 2025 Unit 1.1

5.

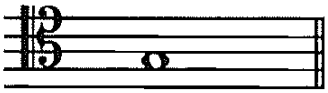

The note shown above is

(A) A

(B) B

(C) C

(D) G